Practice Midterm Exam – EE 221 Circuits II
University of Nevada, Las Vegas

NAME: _____

Closed book and notes. No extra paper, do your work on this exam, use the back if needed.
Show your work for credit and be neat!

1.

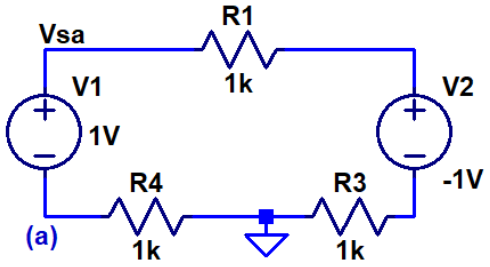

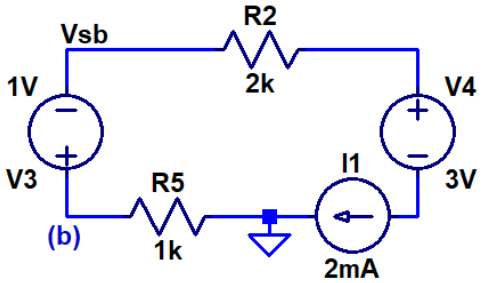

Find Vsa and Vsb in the following circuits. (10 points)

2.

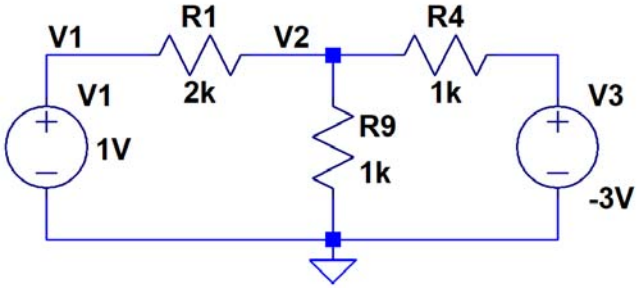

Find V1 and V2 in the following circuit **using mesh analysis**. (10 points)

3.

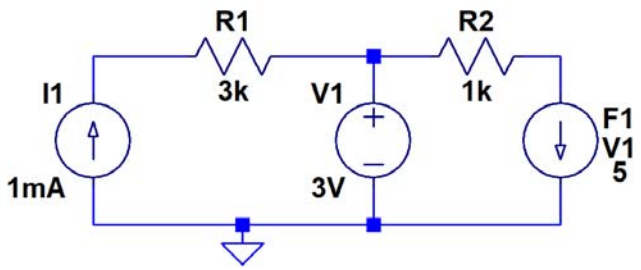

Find the current through V1. (10 points)

4.

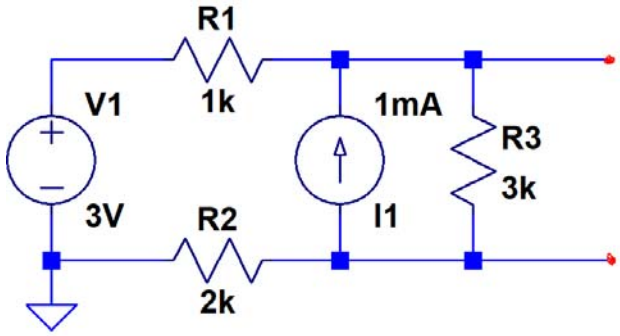

Find the Thevenin equivalent of the following circuit at the port indicated by the red dots. (10 points)

5.

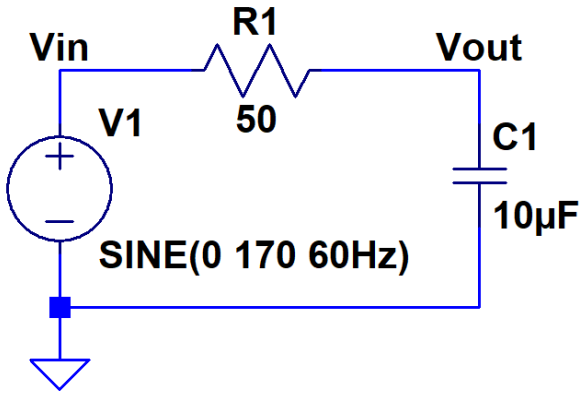

Find the AC current (write an equation) flowing in the following circuit. (10 points)

6.

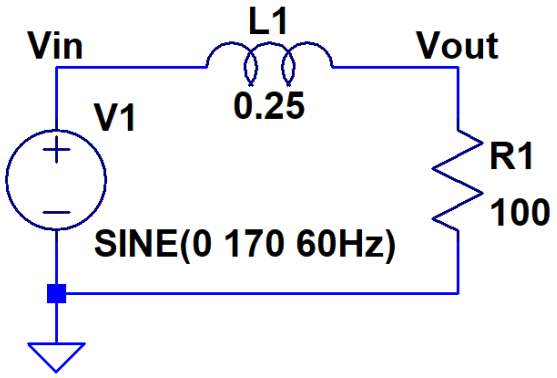

Find Vout in the following circuit and sketch on the same plot with Vin, showing the phase shift and magnitude. (15 points)

7.

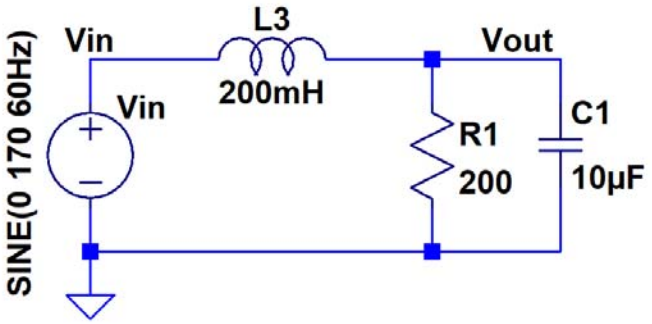

Find Vout in the following circuit and sketch in the time-domain, along with Vin, showing the phase shift and magnitude. (20 points)

8. Determine, and sketch, the frequency response (both magnitude and phase) of the circuit in problem 6. From your plots what are the magnitude and phase shifts at 60 Hz? How do these compare to the answers you got in problem 6? (15 points)